MathTeacherCoach.com

Division as an Unknown Factor: The Number of Groups

Unit 1 Lesson 5

What is the number of groups?

In division, we look for factors by **having equal amounts of items inside each group**. Each group contains the same amount of objects inside. The number deciding how many times the total will be separated into having the same size is called the number of groups, which is a factor of the total. Therefore, we can find the number of groups by dividing the total with the size of the group.

That means that **the total is grouped by the size of each group**. The number of times the total is separated is the answer, which is called the **quotient**.

We can read a division equation **A ÷ B = C** as **A can have a size of B in the number of groups C**.

MathTeacherCoach.com

What is the number of groups?

Total

For example,

15 ÷ 3

can be read as

15 into 3 sized groups

Size of Groups

MathTeacherCoach.com

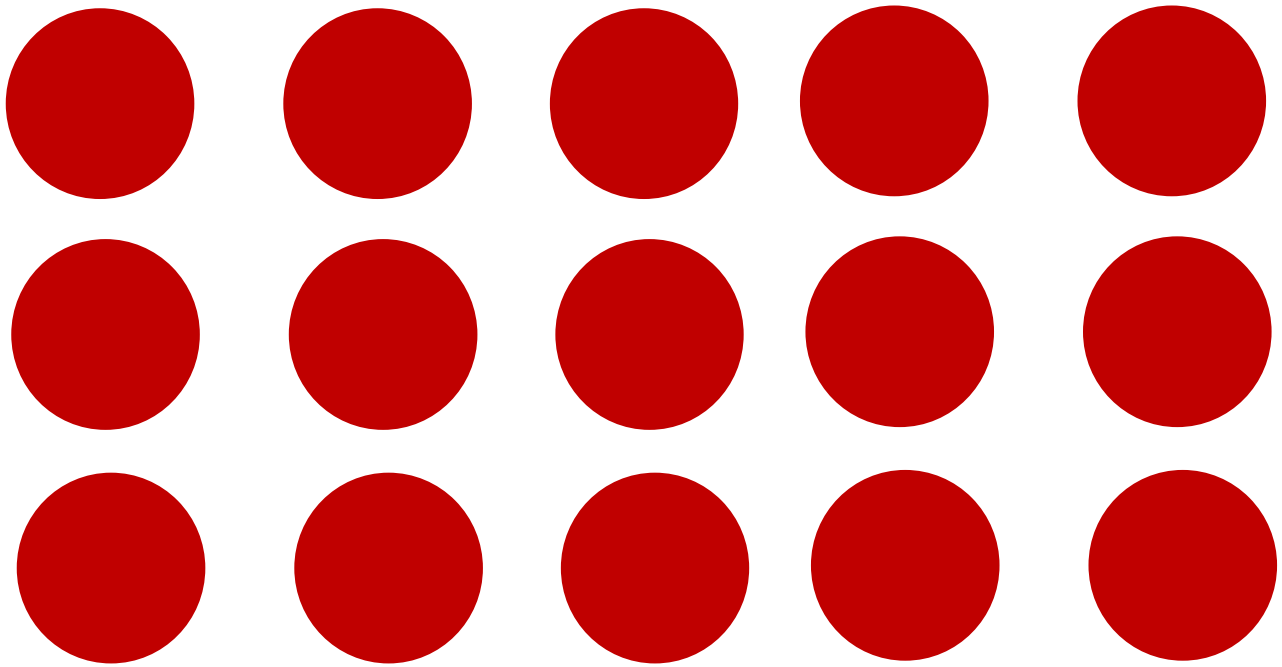

What is the number of groups?

$15 \div 3$

First, draw 15 same-sized objects:

MathTeacherCoach.com

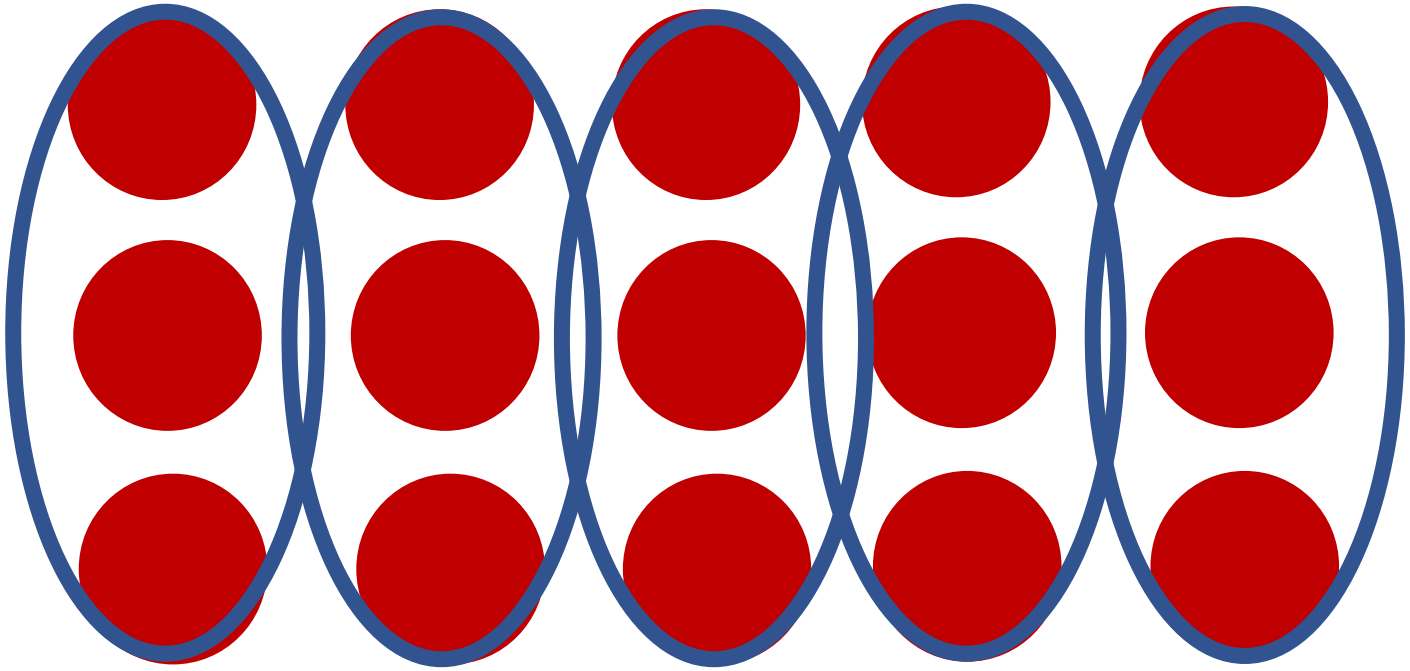

What is the number of groups?

$15 \div 3$

Then, count up to 3 and encircle into one group. Repeat until you've encircled all into groups.

MathTeacherCoach.com

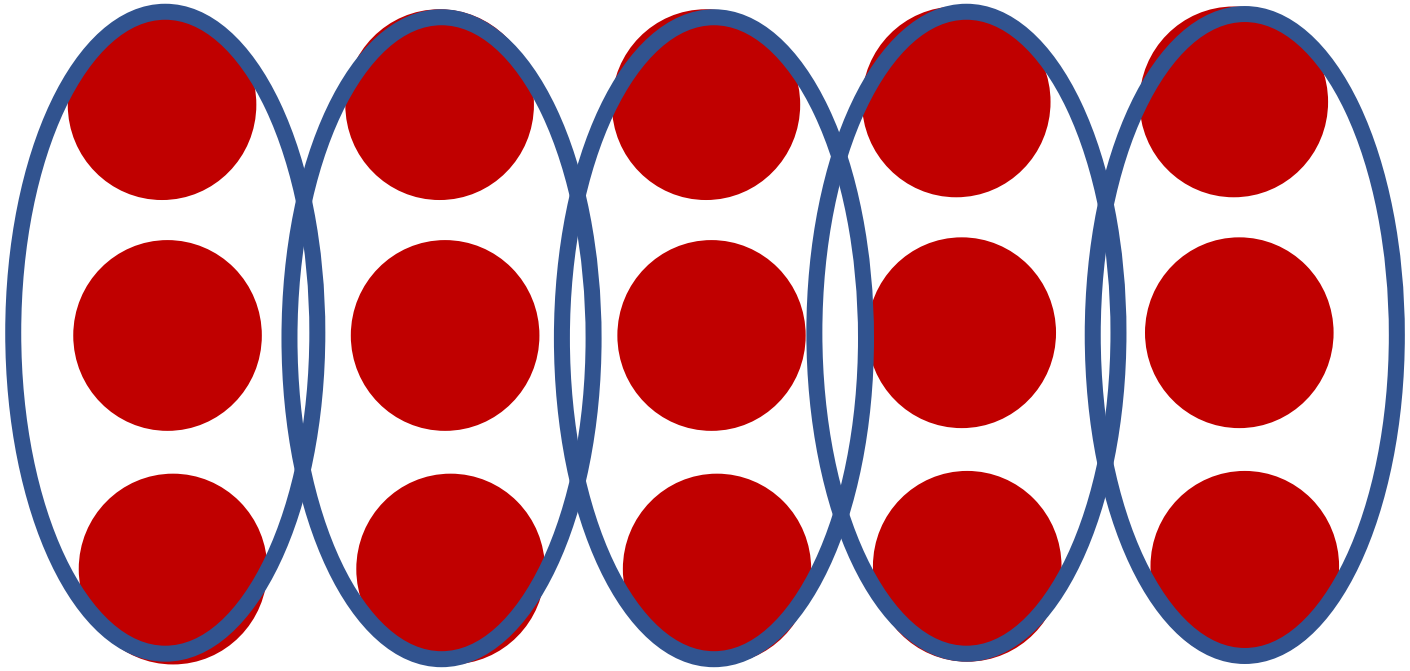

What is the number of groups?

15 ÷ 3

Count all the groups made with the certain size:

There are **5** groups with a size of 3. So, the number of groups is **5**.

MathTeacherCoach.com

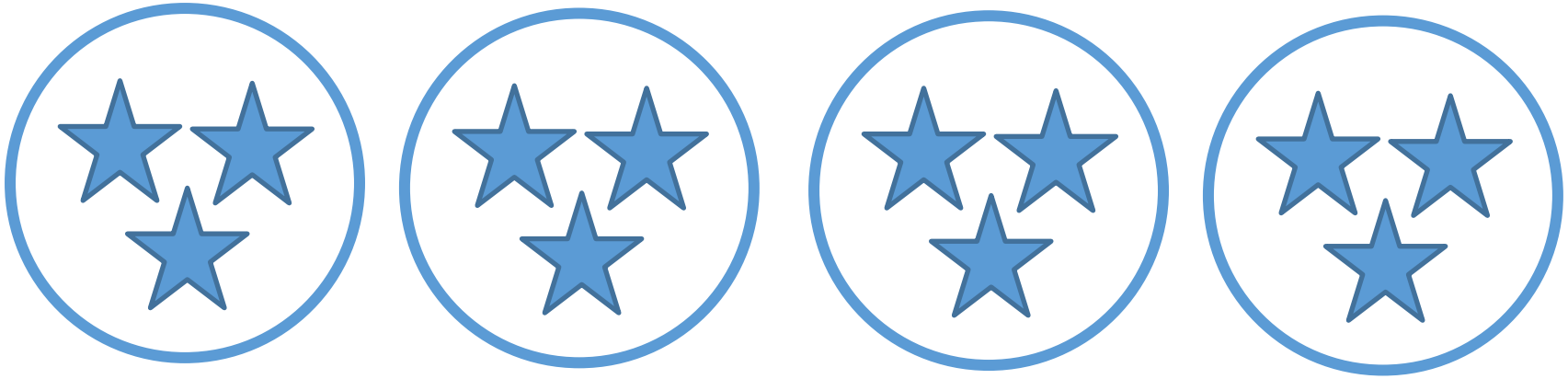

Observe the equal groups:

What is the total number of stars?

12

What is the size of each group?

3

How many groups are there?

4

MathTeacherCoach.com

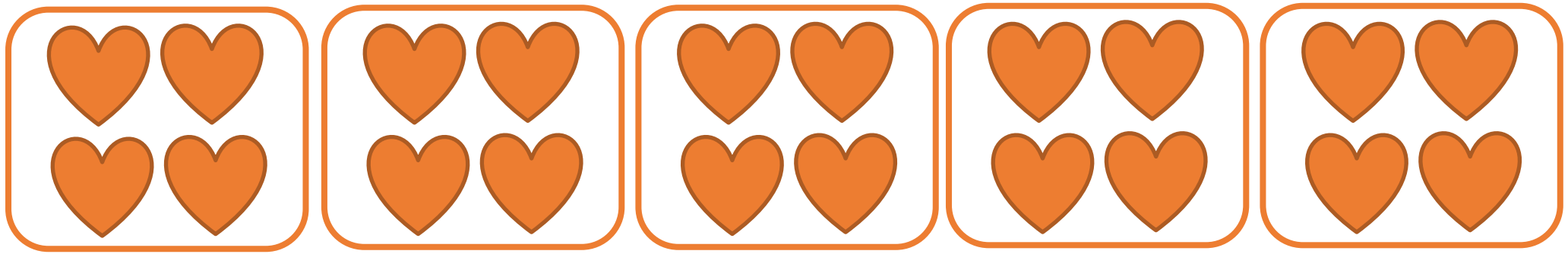

Observe the equal groups:

What is the total number of hearts?

20

What is the size of each group?

4

How many groups are there?

5

MathTeacherCoach.com

¿? Time to Think ¿?

1. If the equation is "total ÷ size of group = number of groups," what are the equations of the two equal groups examples?

Stars: 12 ÷ 3 = 4

Hearts: 20 ÷ 4 = 5

2. Is the number of groups considered a factor?

Yes because the number of groups and the size of groups are a pair. The number of groups multiplied to the size will have a product. They are factors of that product.

MathTeacherCoach.com

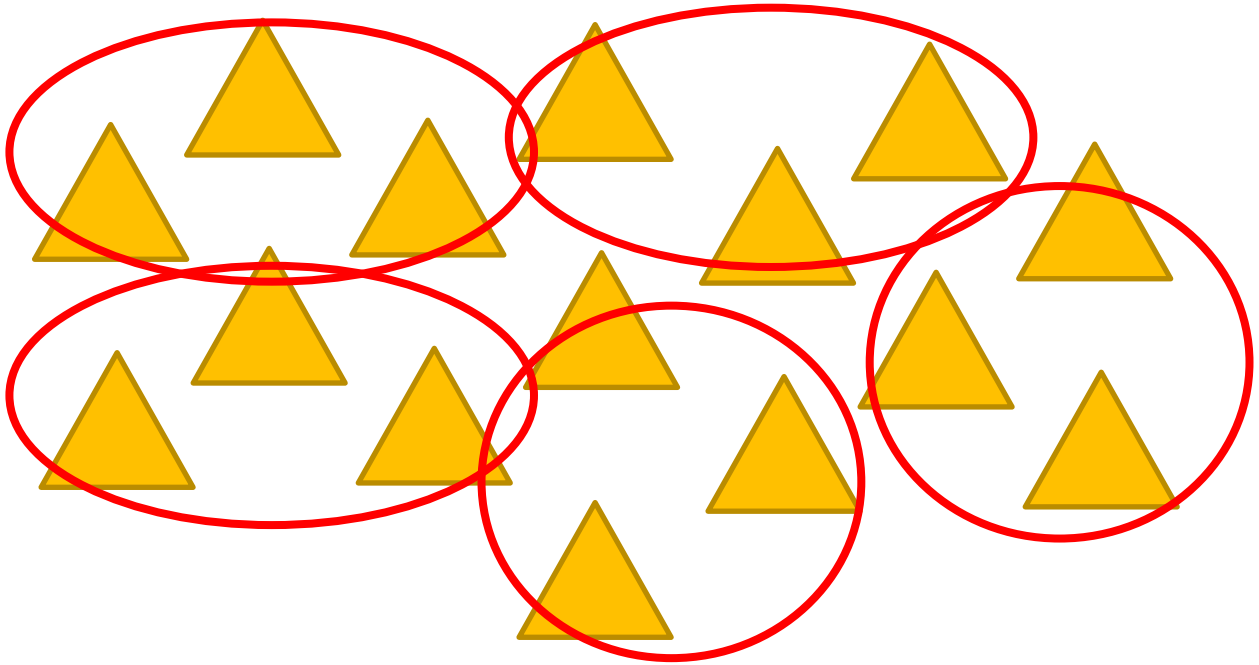

Encircle the triangles into groups of 3.

How many groups are there?

5

15 ÷ 3 = 5

MathTeacherCoach.com

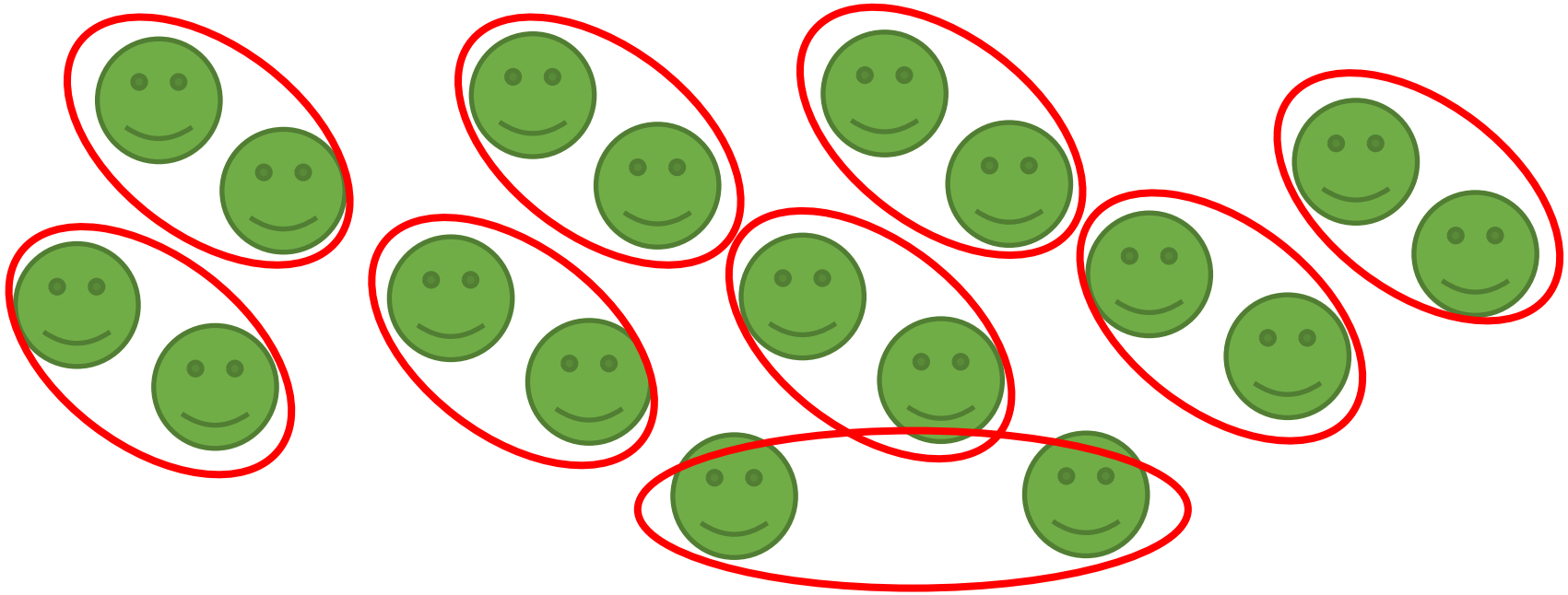

Encircle the smiley faces into groups of 2.

How many groups are there?

9

18 ÷ 2 = 9

MathTeacherCoach.com

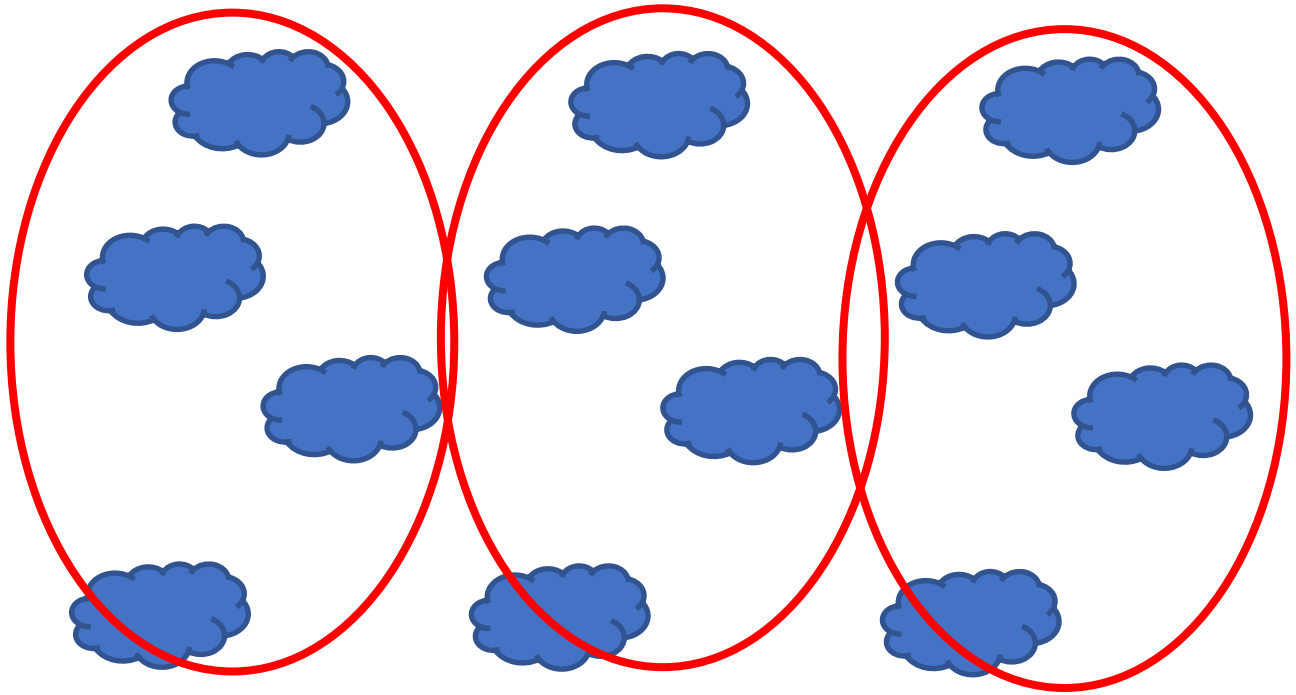

Encircle the clouds into groups of 4.

How many groups are there?

3

12 ÷ 4 = 3

MathTeacherCoach.com

¿? Time to Think ¿?

1. Does having 6 groups of a number have the same answer as a number of groups of 6?

Yes. Having 6 groups of something can be interchanged with having groups of 6. For example, 6 groups of 2 is 12. It is the same as 2 groups of 6 is 12.

2. If there are 2 groups of 4, what is the division equation wherein the quotient is the number of groups?

2 x 4 = 8. So, total ÷ size of groups = number of groups will be 8 ÷ 4 = 2.

MathTeacherCoach.com

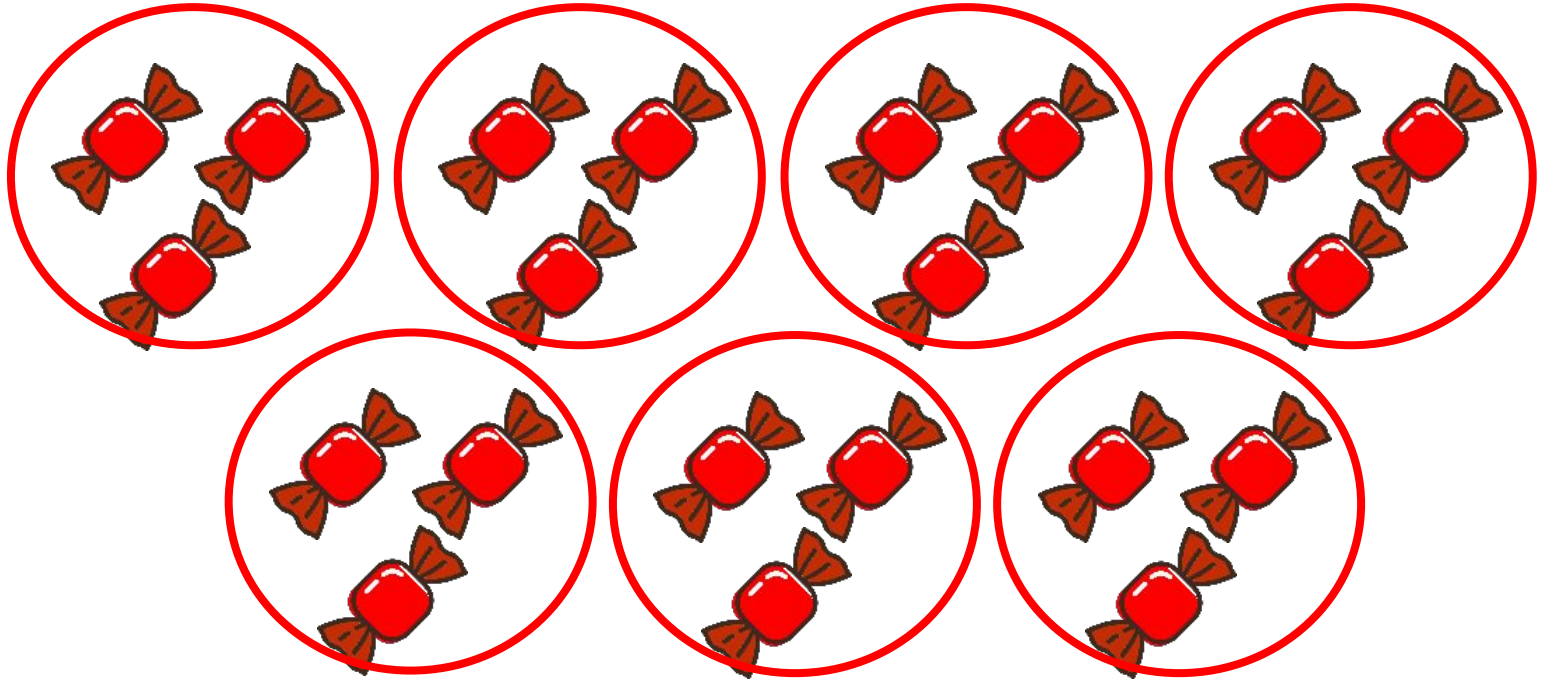

Tiffany has 21 candies. She wants to have packs of 3 candies each.

How many packs will she have?

Draw a total of 21 candies and encircle into groups 3

There are 7 packs of candies.

MathTeacherCoach.com

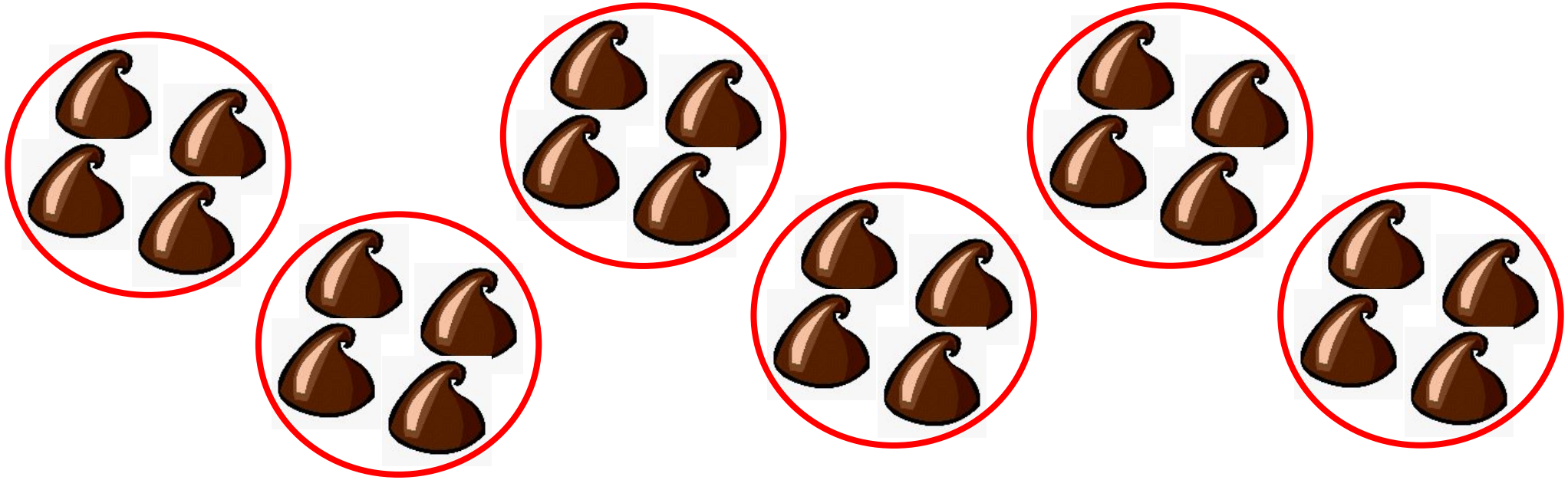

Valerie baked chocolate chip cookies. She has 24 chocolate chips. She put 4 on each cookie. How many cookies did she bake?

Draw a total of 24 chips and encircle into groups 4

There are 6 cookies.

MathTeacherCoach.com

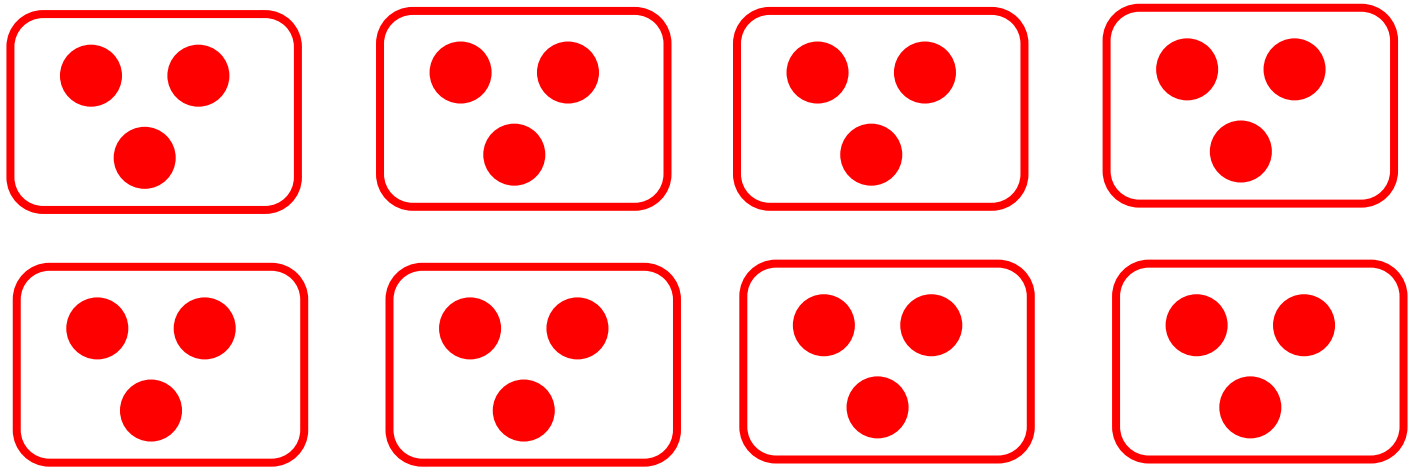

Josh wants to put 3 marbles in each bag. He has 24 marbles. How many bags does he need?

Total is 24 marbles and size is 3 marbles.

24 ÷ 3 **= 8 bags**.

MathTeacherCoach.com

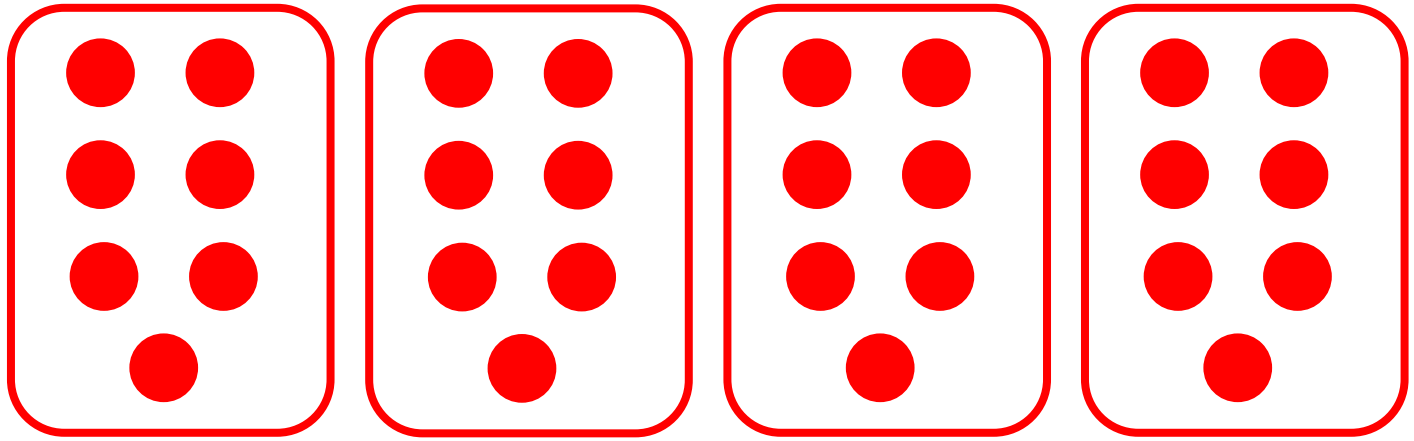

Troy shot 7 hoops per minute. He did 28 hoops. How many minutes did he take shooting basketball hoops?

Total is 28 hoops and size is 7 hoops.

28 ÷ 7 = **4 minutes**.

MathTeacherCoach.com