Name: _____ Period: _____ Date: _____

Division: The Size of the Group Exit Quiz

Math 3

Write the letter of the corresponding size of each group to complete the following equations:

A. 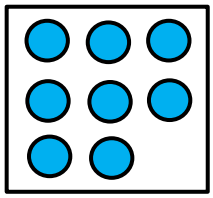

B. 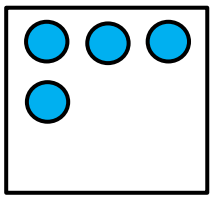

C. 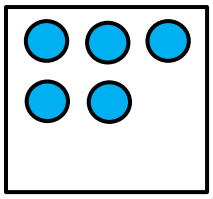

1. 45 ÷ 9 = _____ 32 ÷ 4 = _____ 28 ÷ 7 = _____

Shade the dots to find the size of each group of 42 ÷ 6

2. 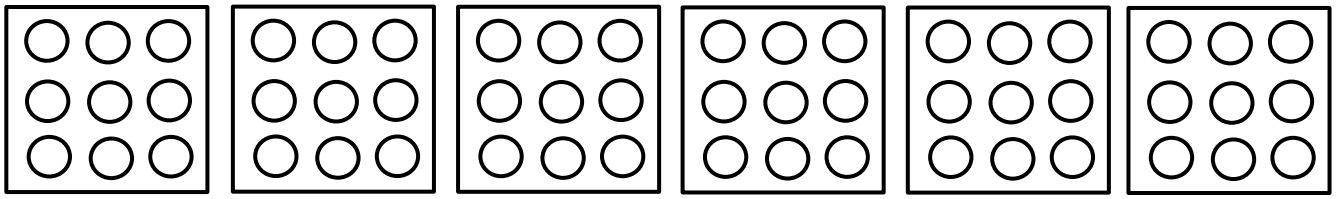

63 ÷ 7

Draw the expression into equal groups to determine the size of each group.

Size of each group: _____

Determine the quotients of the following:

4. 30 separated into 6 groups = _____

5. 56 separated into 7 groups = _____

Copyright © MathTeacherCoach.com