MathTeacherCoach.com

Math 3

1-3 The Meaning of Factors

Name:		Date:	

Copyright © MathTeacherCoach.com

GeometryCoach.com

1-1 Nets and Drawings for Visualizing Geometry

DISCLAIMER: These resources are not created or maintained by GeometryCoach.com. Links should always be verified before students are allowed to freely click on them.

Khan Academy	https://www.khanacademy.org/math/basic-geo/basic-geo-volume-sa/basic-geometry-surface-area/v/nets-of-polyhedra

Common Core Standards	CCSS.MATH.CONTENT.3.OA.A.1 Interpret products of whole numbers, e.g., interpret 5 × 7 as the total number of objects in 5 groups of 7 objects each. *For example, describe a context in which a total number of objects can be expressed as 5 × 7.* CCSS.MATH.CONTENT.3.OA.A.3 Use multiplication and division within 100 to solve word problems in situations involving equal groups, arrays, and measurement quantities, e.g., by using drawings and equations with a symbol for the unknown number to represent the problem.

1-3 The Meaning of Factors

Factors

Copyright © MathTeacherCoach.com

GeometryCoach.com

1-1 Nets and Drawings for Visualizing Geometry

DISCLAIMER: These resources are not created or maintained by GeometryCoach.com. Links should always be verified before students are allowed to freely click on them.

Khan Academy	https://www.khanacademy.org/math/basic-geo/basic-geo-volume-sa/basic-geometry-surface-area/v/nets-of-polyhedra

Identify:

Below is a multiplication equation.

$$7 \times 5 = 35$$

What are the factors?

Answer: 7 and 5

What is their product?

Copyright © MathTeacherCoach.com

GeometryCoach.com

1-1 Nets and Drawings for Visualizing Geometry

DISCLAIMER: These resources are not created or maintained by GeometryCoach.com. Links should always be verified before students are allowed to freely click on them.

Khan Academy	https://www.khanacademy.org/math/basic-geo/basic-geo-volume-sa/basic-geometry-surface-area/v/nets-of-polyhedra

Answer: 35

Factors

Situation 1:

My product is 32. The two factors are directly related to each other. If you multiply the first factor by 2, you will get the other factor. These two factors have a product of 32.

Copyright © MathTeacherCoach.com

GeometryCoach.com

1-1 Nets and Drawings for Visualizing Geometry

DISCLAIMER: These resources are not created or maintained by GeometryCoach.com. Links should always be verified before students are allowed to freely click on them.

Khan Academy	https://www.khanacademy.org/math/basic-geo/basic-geo-volume-sa/basic-geometry-surface-area/v/nets-of-polyhedra

What do you think are the factors of 32 that apply to the description?

_ X _

How many factors does 32 have?

Situation 2:

My product is 42. The two factors are consecutive to each other. The two factors

Copyright © MathTeacherCoach.com

GeometryCoach.com

1-1 Nets and Drawings for Visualizing Geometry

DISCLAIMER: These resources are not created or maintained by GeometryCoach.com. Links should always be verified before students are allowed to freely click on them.

Khan Academy	https://www.khanacademy.org/math/basic-geo/basic-geo-volume-sa/basic-geometry-surface-area/v/nets-of-polyhedra

have a sum of 13. These two factors have a product of 42.

What do you think are the factors of 42 that apply to the description?

_ X _

How many factors does 42 have?

Copyright © MathTeacherCoach.com

GeometryCoach.com

1-1 Nets and Drawings for Visualizing Geometry

DISCLAIMER: These resources are not created or maintained by GeometryCoach.com. Links should always be verified before students are allowed to freely click on them.

Khan Academy	https://www.khanacademy.org/math/basic-geo/basic-geo-volume-sa/basic-geometry-surface-area/v/nets-of-polyhedra

Part A: Task Cards

Match the pink card to the blue card by getting the pair of factors that multiply to 36.

1.	**a.**

Copyright © MathTeacherCoach.com

GeometryCoach.com

1-1 Nets and Drawings for Visualizing Geometry

DISCLAIMER: These resources are not created or maintained by GeometryCoach.com. Links should always be verified before students are allowed to freely click on them.

Khan Academy	https://www.khanacademy.org/math/basic-geo/basic-geo-volume-sa/basic-geometry-surface-area/v/nets-of-polyhedra

36

2

2.
3

b.
6

Copyright © MathTeacherCoach.com

GeometryCoach.com

1-1 Nets and Drawings for Visualizing Geometry

DISCLAIMER: These resources are not created or maintained by GeometryCoach.com. Links should always be verified before students are allowed to freely click on them.

Khan Academy	https://www.khanacademy.org/math/basic-geo/basic-geo-volume-sa/basic-geometry-surface-area/v/nets-of-polyhedra

3.
18
c.
12

Copyright © MathTeacherCoach.com

GeometryCoach.com

1-1 Nets and Drawings for Visualizing Geometry

DISCLAIMER: These resources are not created or maintained by GeometryCoach.com. Links should always be verified before students are allowed to freely click on them.

Khan Academy	https://www.khanacademy.org/math/basic-geo/basic-geo-volume-sa/basic-geometry-surface-area/v/nets-of-polyhedra

4.
6

d.
4

Copyright © MathTeacherCoach.com

GeometryCoach.com

1-1 Nets and Drawings for Visualizing Geometry

DISCLAIMER: These resources are not created or maintained by GeometryCoach.com. Links should always be verified before students are allowed to freely click on them.

Khan Academy	https://www.khanacademy.org/math/basic-geo/basic-geo-volume-sa/basic-geometry-surface-area/v/nets-of-polyhedra

5.
9

e.
1

Part B: List down all the factors of the following products. Afterwards, get the sum of the factors.

Copyright © MathTeacherCoach.com

GeometryCoach.com

1-1 Nets and Drawings for Visualizing Geometry

DISCLAIMER: These resources are not created or maintained by GeometryCoach.com. Links should always be verified before students are allowed to freely click on them.

Khan Academy	https://www.khanacademy.org/math/basic-geo/basic-geo-volume-sa/basic-geometry-surface-area/v/nets-of-polyhedra

1. 50

2. 45

Copyright © MathTeacherCoach.com

GeometryCoach.com

1-1 Nets and Drawings for Visualizing Geometry

DISCLAIMER: These resources are not created or maintained by GeometryCoach.com. Links should always be verified before students are allowed to freely click on them.

Khan Academy	https://www.khanacademy.org/math/basic-geo/basic-geo-volume-sa/basic-geometry-surface-area/v/nets-of-polyhedra

3. 24

4. 27

Copyright © MathTeacherCoach.com

GeometryCoach.com

1-1 Nets and Drawings for Visualizing Geometry

DISCLAIMER: These resources are not created or maintained by GeometryCoach.com. Links should always be verified before students are allowed to freely click on them.

Khan Academy	https://www.khanacademy.org/math/basic-geo/basic-geo-volume-sa/basic-geometry-surface-area/v/nets-of-polyhedra

Part C: Odd Man Out

Cross out the number that is not a factor of the given product.

Copyright © MathTeacherCoach.com

GeometryCoach.com

1-1 Nets and Drawings for Visualizing Geometry

DISCLAIMER: These resources are not created or maintained by GeometryCoach.com. Links should always be verified before students are allowed to freely click on them.

Khan Academy	https://www.khanacademy.org/math/basic-geo/basic-geo-volume-sa/basic-geometry-surface-area/v/nets-of-polyhedra

1. 21	21	7	2
2. 33	12	3	1
3. 12	8	12	6
4. 40	5	6	8
5. 32	32	1	5

Copyright © MathTeacherCoach.com

GeometryCoach.com

1-1 Nets and Drawings for Visualizing Geometry

DISCLAIMER: These resources are not created or maintained by GeometryCoach.com. Links should always be verified before students are allowed to freely click on them.

Khan Academy	https://www.khanacademy.org/math/basic-geo/basic-geo-volume-sa/basic-geometry-surface-area/v/nets-of-polyhedra

6. 54

13	6	9

ANSWER KEY

Situation 1 **4 x 8**
6 factors

Situation 2 **6 x 7**
8 factors

Part A: **1. e.**
2. c.
3. a.
4. b.
5. d.

Part B:

1. **1, 2, 5, 10, 25, 50**
Sum: 93

Copyright © MathTeacherCoach.com

GeometryCoach.com

1-1 Nets and Drawings for Visualizing Geometry

DISCLAIMER: These resources are not created or maintained by GeometryCoach.com. Links should always be verified before students are allowed to freely click on them.

Khan Academy	https://www.khanacademy.org/math/basic-geo/basic-geo-volume-sa/basic-geometry-surface-area/v/nets-of-polyhedra

2. **1, 3, 5, 9, 15, 45**
Sum: 78

3. **1, 2, 3, 4, 6, 8, 12, 24**
Sum: 60

4. **1, 3, 9, 27**
Sum: 40

Part C:

1. **2**

2. **12**

3. **8**

4. **6**

5. **5**

6. **13**

Copyright © MathTeacherCoach.com

GeometryCoach.com

1-1 Nets and Drawings for Visualizing Geometry

DISCLAIMER: These resources are not created or maintained by GeometryCoach.com. Links should always be verified before students are allowed to freely click on them.

Khan Academy	https://www.khanacademy.org/math/basic-geo/basic-geo-volume-sa/basic-geometry-surface-area/v/nets-of-polyhedra