Name: _____ Period: _____ Date: _____

The Area of Polygons Through Composition and Decomposition Exit Quiz

Part 1: Find the length of the unknown sides.

1.

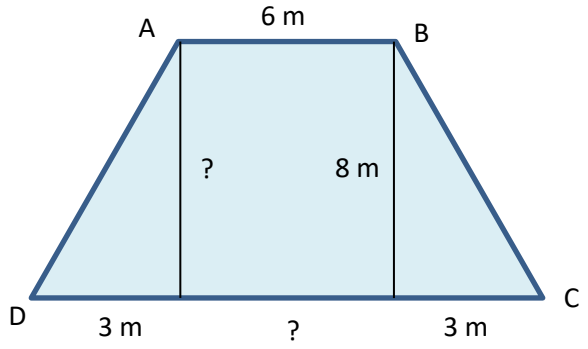

2.

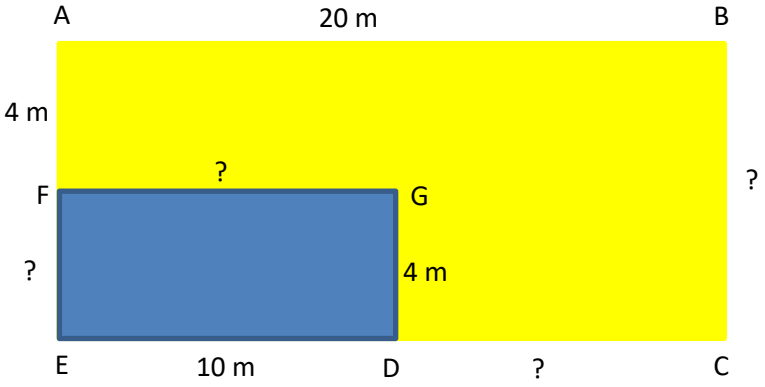

Part 2: Find the area of the following polygons by decomposition.

1.

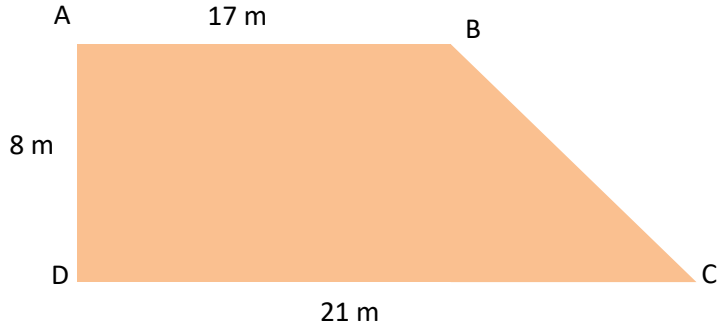

Copyright © PreAlgebraCoach.com

PreAlgebraCoach.com

Name: _____ Period: _____ Date: _____

The Area of Polygons Through Composition and Decomposition Exit Quiz

2.

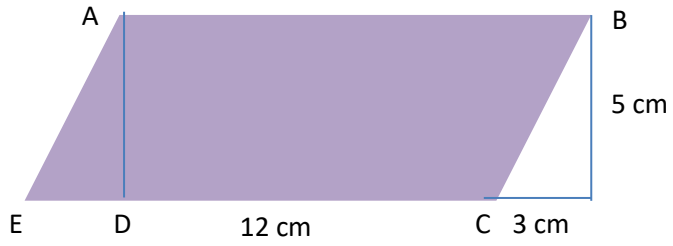

3.

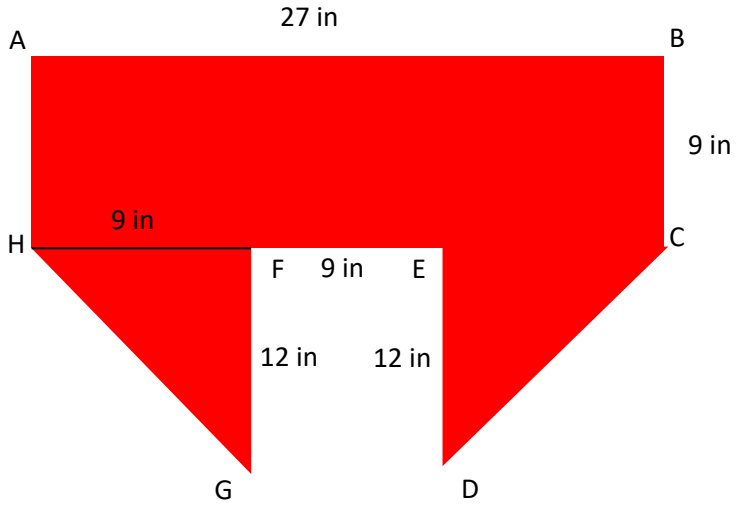