Name: _____ Period: _____ Date: _____

Classifying 2-Dimensional Shapes

Assignment

Math 5

Part 1: Classify the following triangles by its sides.

1.

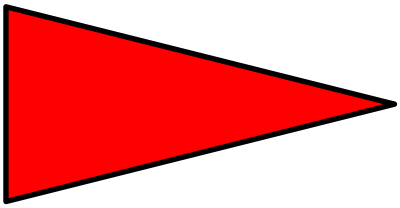

2.

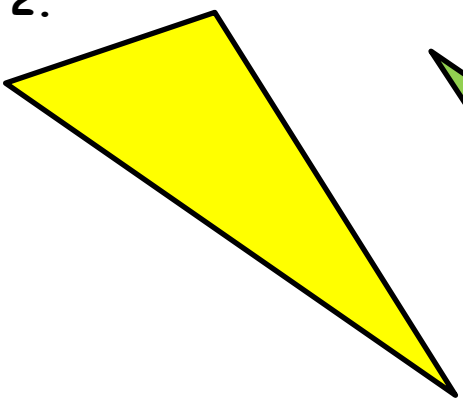

3.

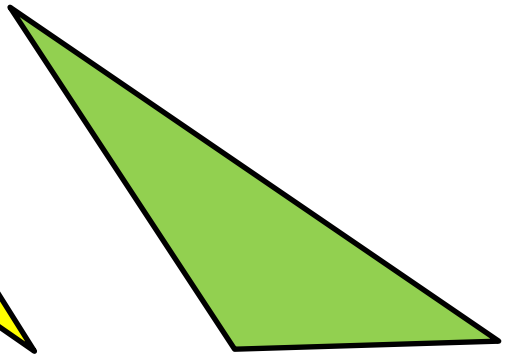

4.

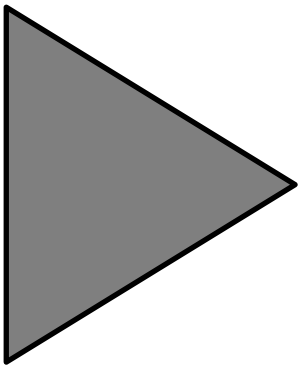

5.

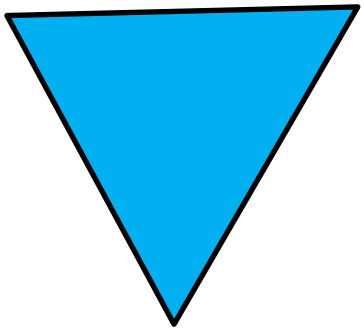

6.

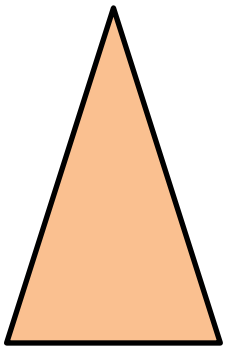

Copyright © MathTeacherCoach.com

MathTeacherCoach.com

Name: _____ Period: _____ Date: _____

Classifying 2-Dimensional Shapes

Assignment
Math 5

Part 2: Classify the following triangles by its angles.

1.

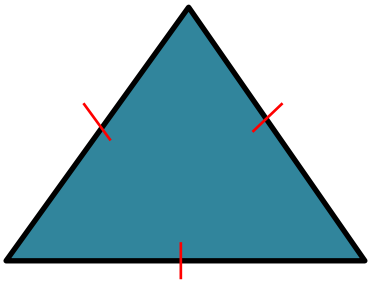

2.

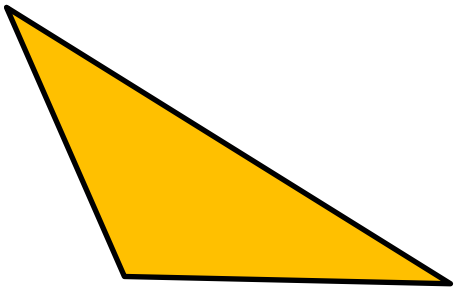

3.

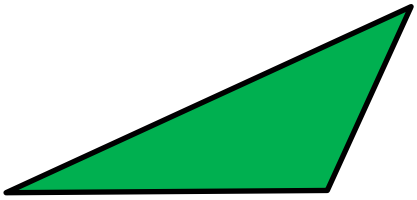

4.

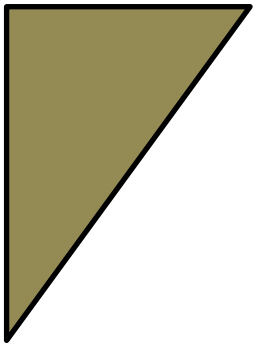

5.

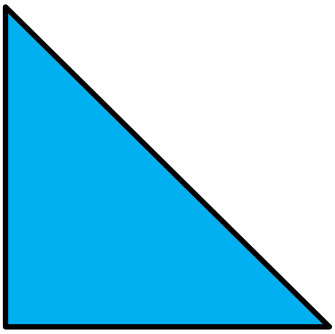

6.

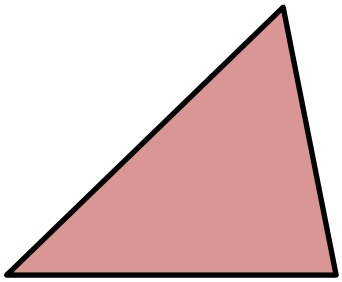

Copyright © MathTeacherCoach.com

MathTeacherCoach.com

Name: _____ Period: _____ Date: _____

Classifying 2-Dimensional Shapes

Assignment
Math 5

Part 3: Classify the following trapezoids.

1.

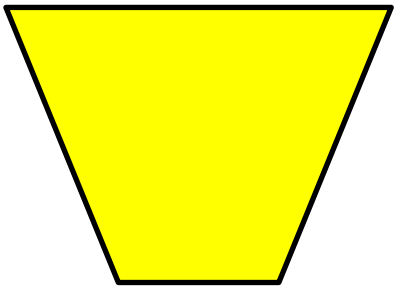

2.

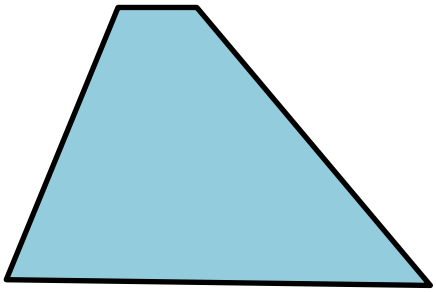

3.

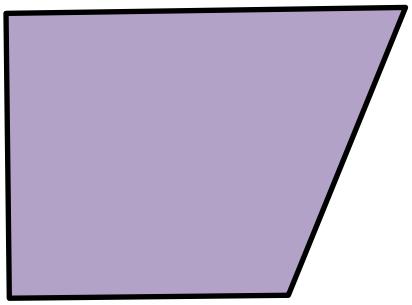

Part 4: Tell whether you agree to the given statement below. Explain your thoughts.

" An obtuse triangle can have 2 obtuse angles."

Justify your thoughts: _____

_____

_____

Copyright © MathTeacherCoach.com

MathTeacherCoach.com